0	1
2	3
4	5
6	7
8	9

Nome: MATHEUS

ATIVIDADE

1 -

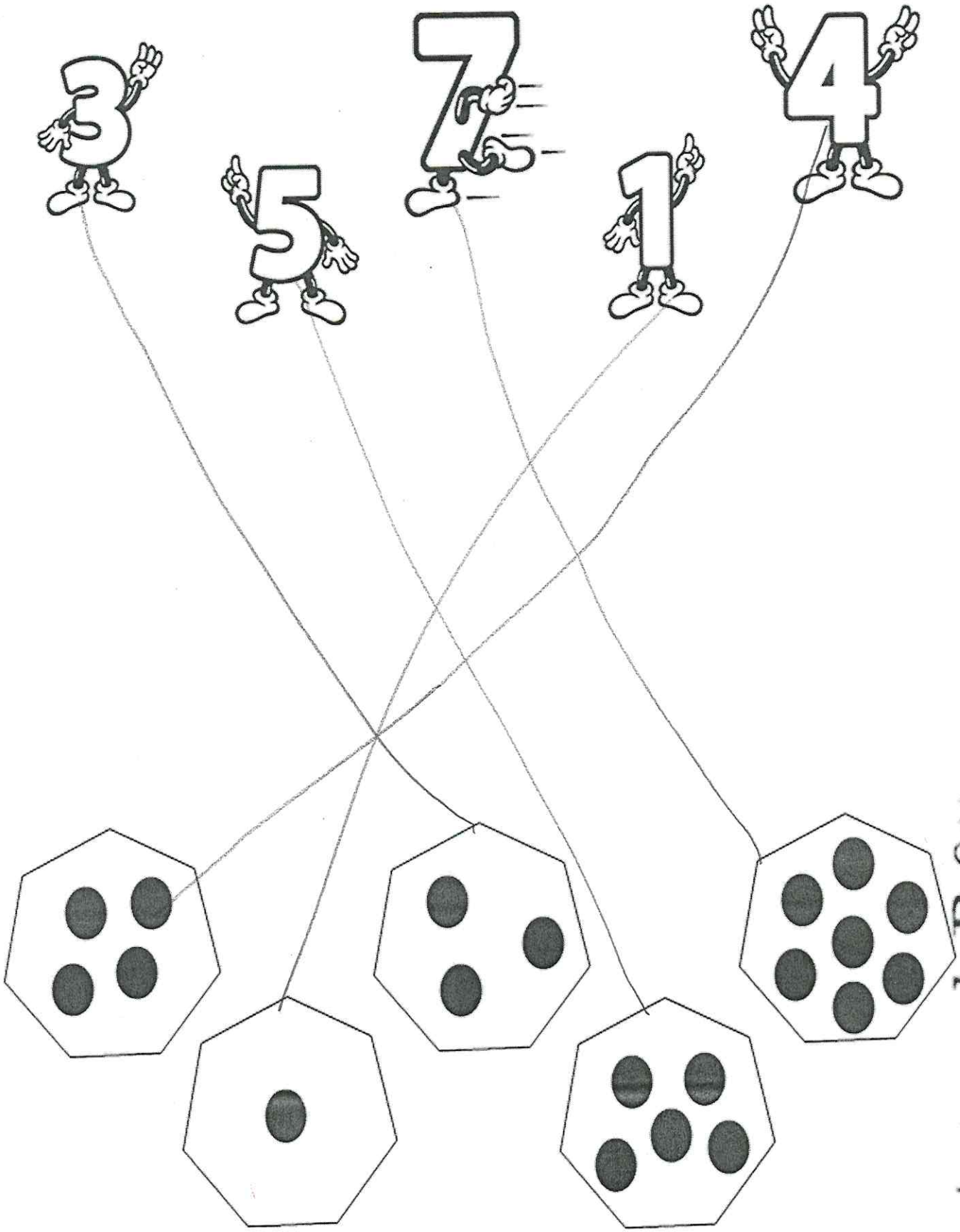

LIGUE CORRETAMENTE:

Armário do Professor

Nome:_____

ATIVIDADE

1 -

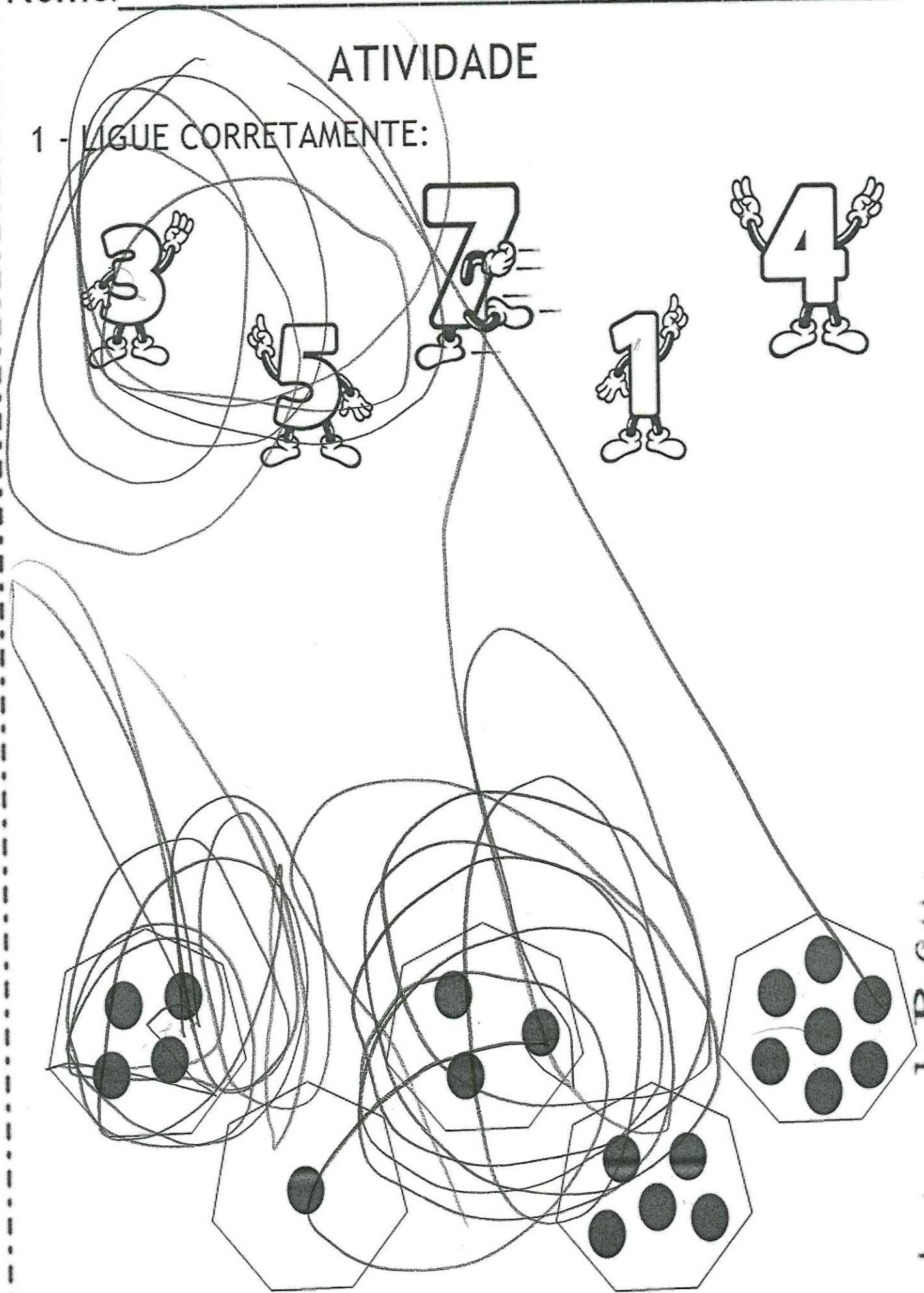

LIGUE CORRETAMENTE:

Armário do Professor

Aluno: MATHEUS

1)

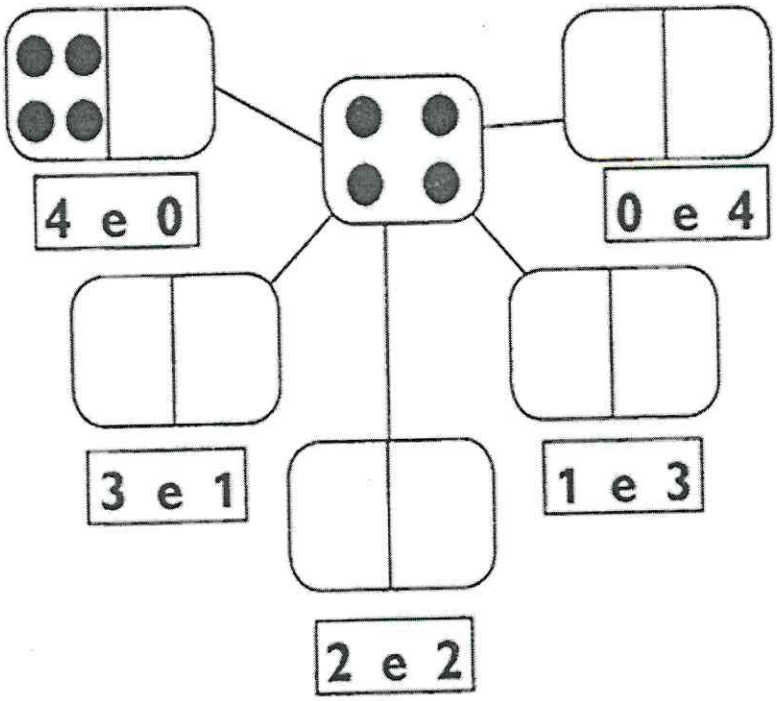

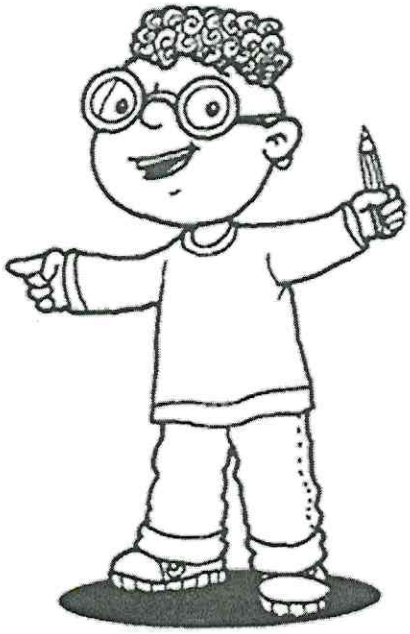

DISTRIBUA O CONJUNTO DE 4 ELEMENTOS DE TODAS AS MANEIRAS POSSÍVEIS. JÁ COMECEI.

2) ORGANIZE AS ADIÇÕES DOS CONJUNTOS ABAIXO. VEJA O MODELO.

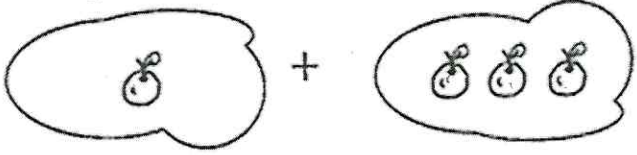

1 + 3 = 4

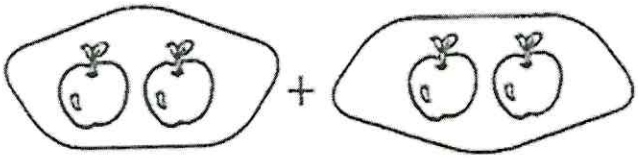

1 + 3 = 4

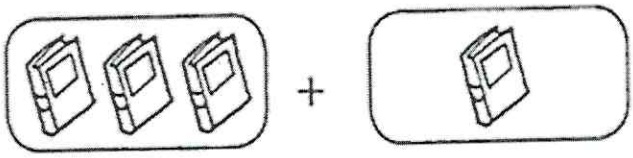

3 + 1 = 4

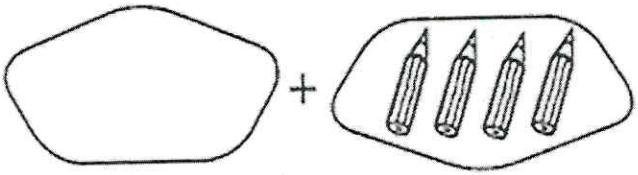

4 + ____ = ____

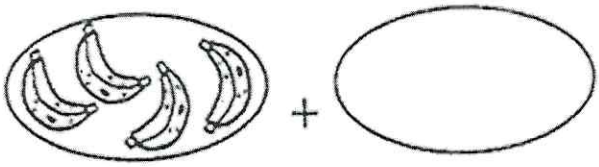

____ + ____ = 4

Aluno: _____

1)

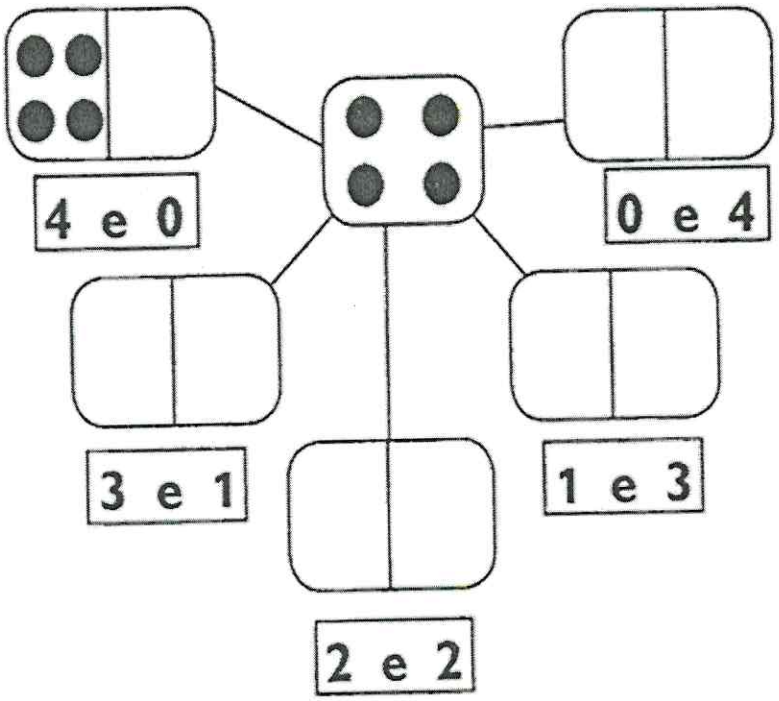

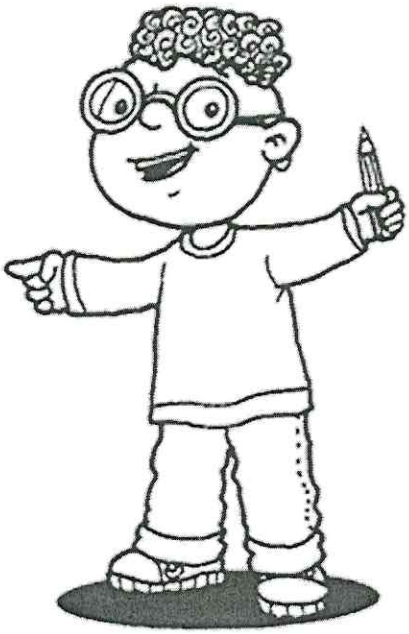

DISTRIBUA O CONJUNTO DE 4 ELEMENTOS DE TODAS AS MANEIRAS POSSÍVEIS. JÁ COMECEI.

2) ORGANIZE AS ADIÇÕES DOS CONJUNTOS ABAIXO. VEJA O MODELO.

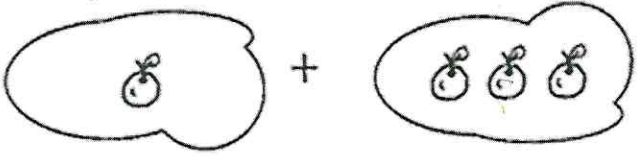

1 + 3 = 4

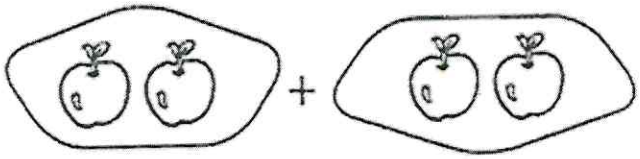

_____ + _____ = _____

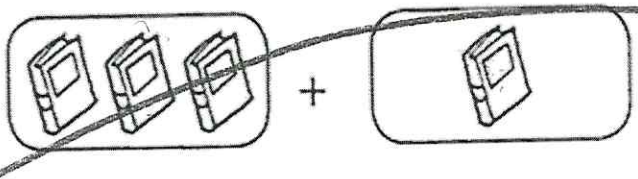

_____ + _____ = _____

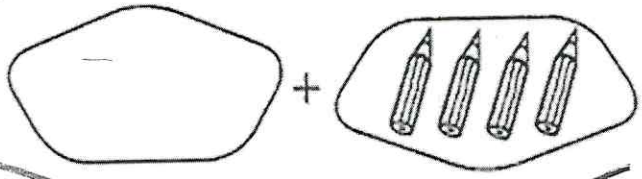

_____ + _____ = _____

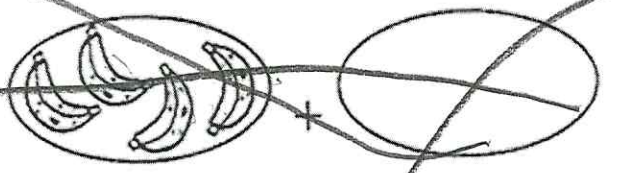

_____ + _____ = _____

Aluno: _____

SOMANDO COM OS DADOS

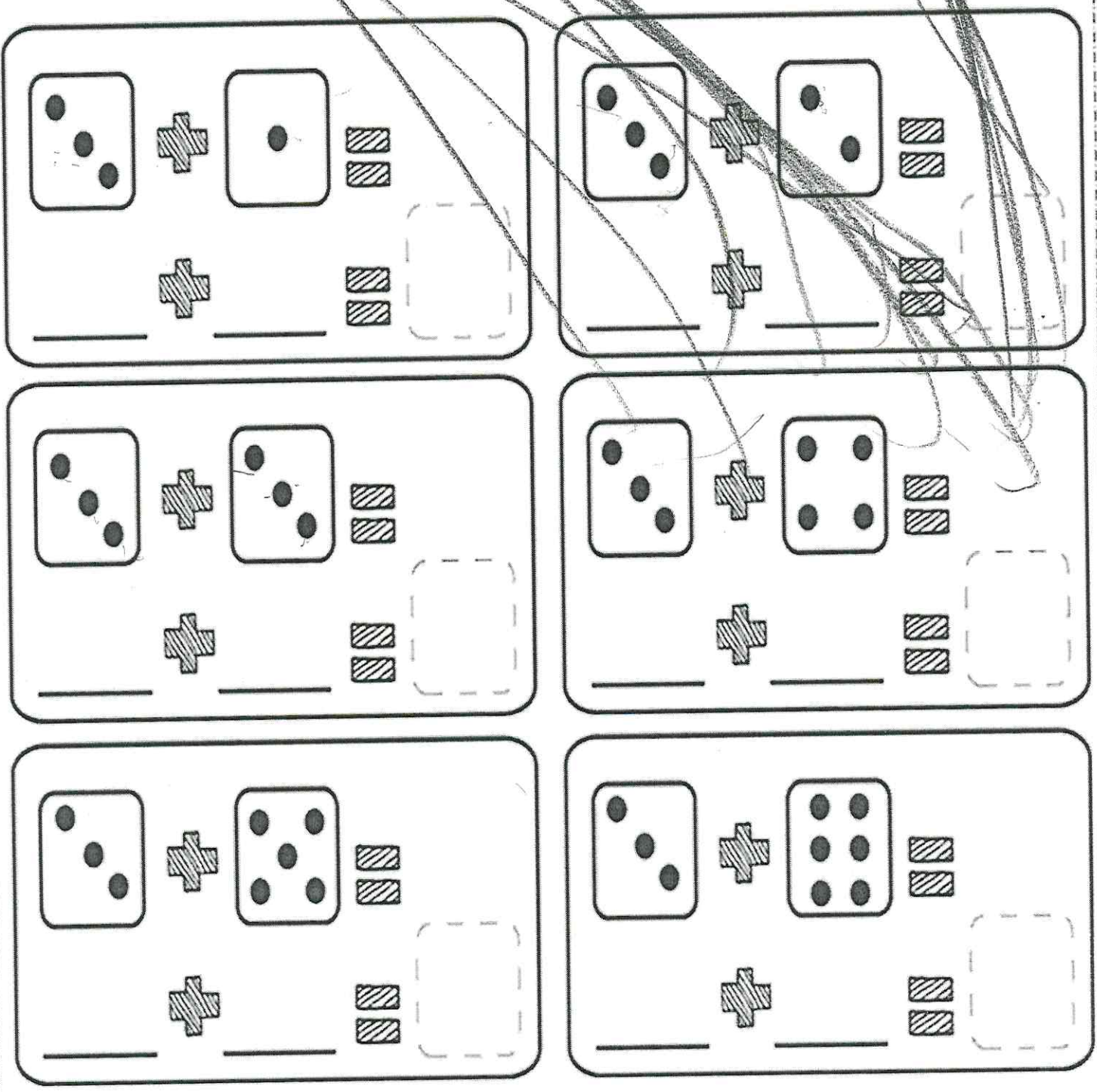

0 1 2 3 4 5 6 7 8 9

Aluno: MATHEUS

SOMANDO COM OS DADOS

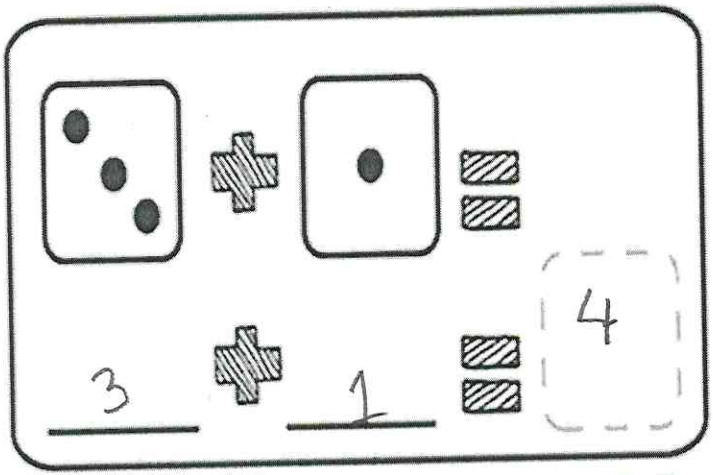

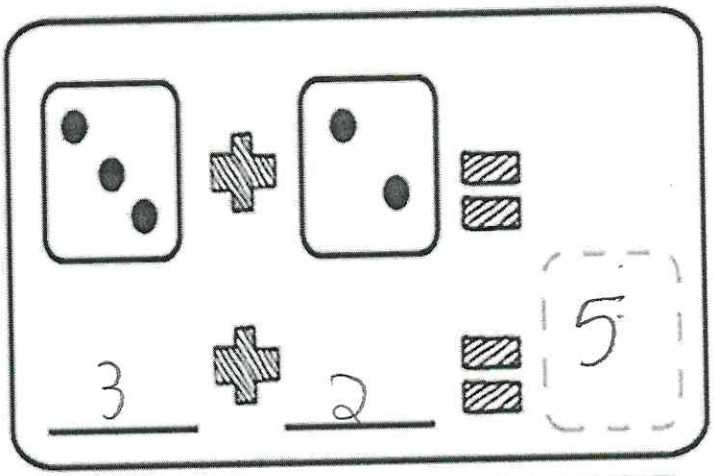

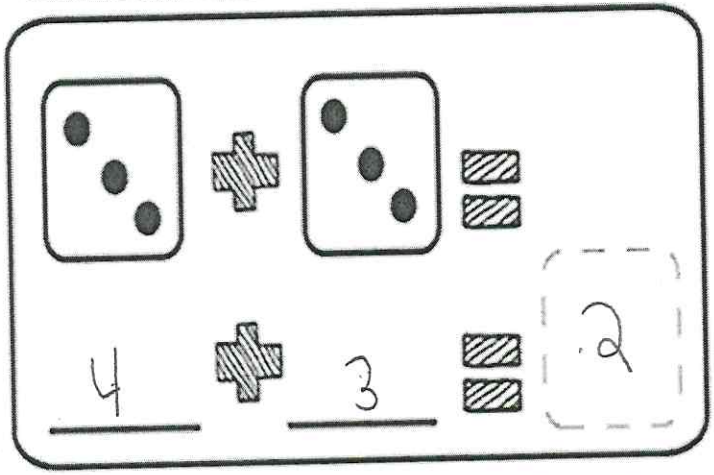

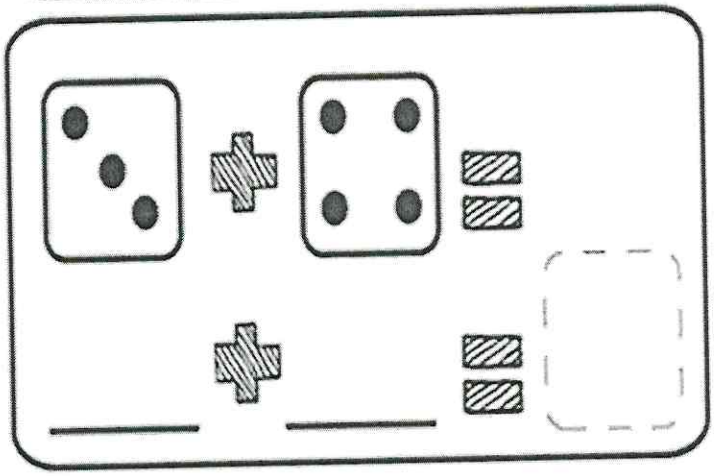

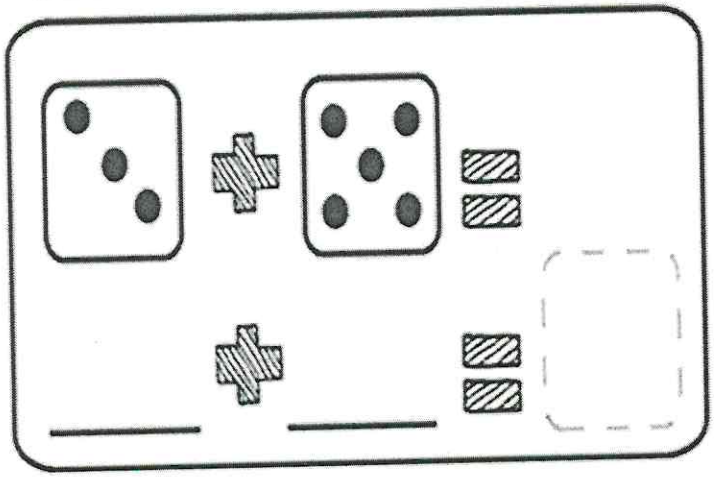

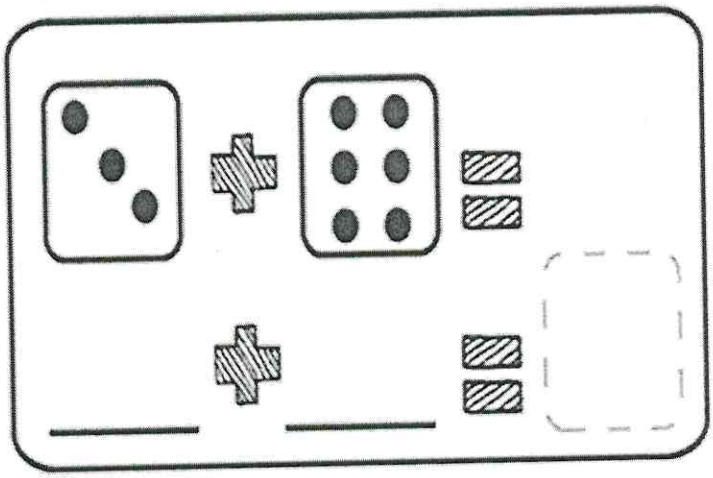

0 1 2 3 4 5 6 7 8 9